0-7682-3492-1BIMATHPACKET01.qxd:Layout 1 7/21/09 1:45 PM Page 26

Name _____

Pieces of Pie

Color to show each fraction. The first one has been done for you.

1.

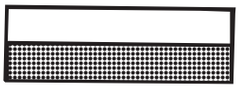

$\frac{1}{2}$

2.

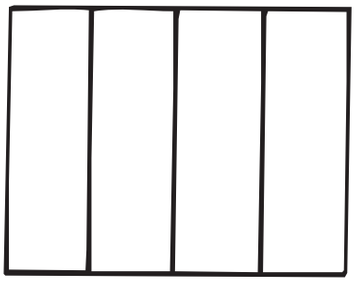

$\frac{3}{4}$

3.

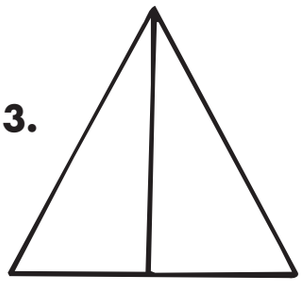

$\frac{1}{2}$

4.

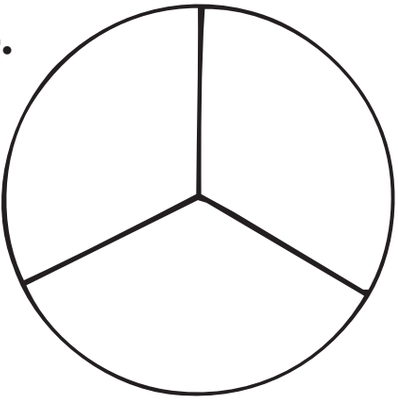

$\frac{1}{3}$

5.

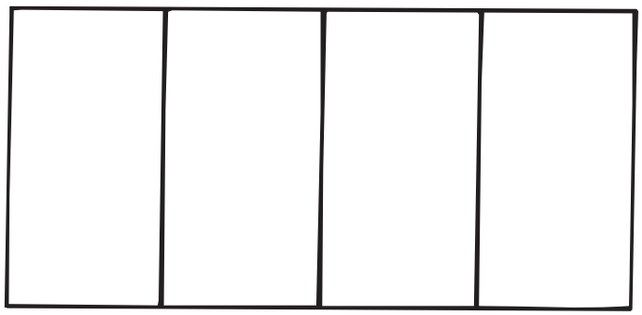

$\frac{2}{4}$

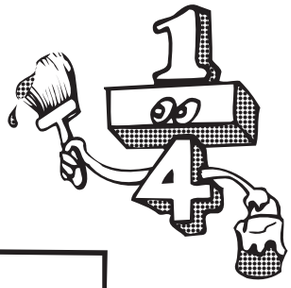

6.

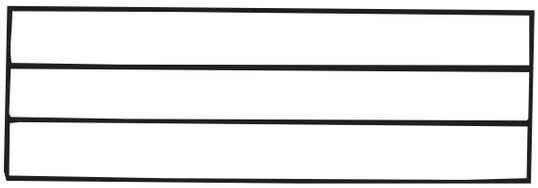

$\frac{2}{3}$

7.

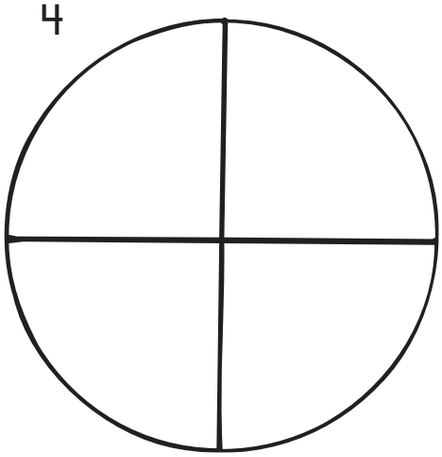

$\frac{1}{4}$